



Me llamo:

20s Practice



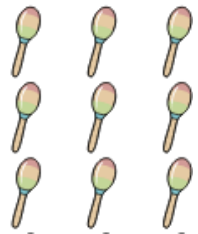
20 footballs arranged in two rows of ten.

+



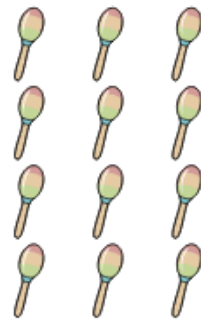
20 footballs arranged in two rows of ten.

=



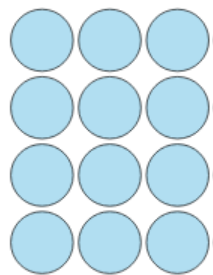
9 maracas arranged in three columns of three.

+



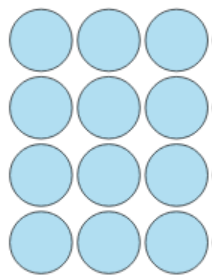
12 maracas arranged in four columns of three.

=



12 blue circles arranged in four rows of three.

+




12 blue circles arranged in four rows of three.


=

Me llamo:

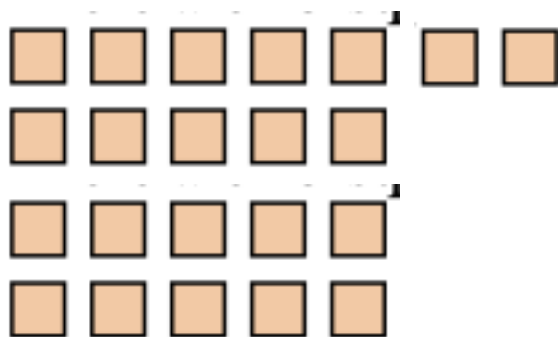
20s Practice



$$\square - 23 = \square$$



$$\square - 21 = \square$$



$$\square - 15 = \square$$