Me llamo:

Counting by Decenas

Diez 10
Veinte 20
Treinta 30
Cuarenta 40
Cincuenta 50
Sesenta 60
Setenta 70
Ochenta 80
Noventa 90
Cien 100

$40 + 50 =$ _____

$50 + 20 =$ _____

$60 + 20 =$ _____

$70 + 10 =$ _____

Me llamo:

Counting by Decenas

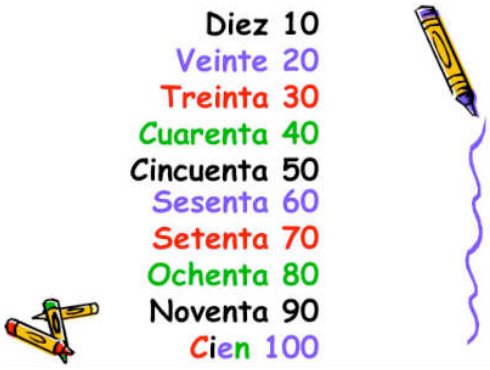

Complete the pattern. Then write your answer in both standard form and word form.

30	**40**		**60**

80		**60**	**50**

10	**20**	**30**	

100		**80**	**70**